Counting in Tens

Fill in the missing numbers. Use this number line to help you.

10 20 30 40 50 60 70 80 90 100

1. 20 30 40 ___ ___

2. 40 50 60 ___ ___

3. 0 10 20 ___ ___

4. ___ 40 ___ 60 ___

5. 50 40 ___ ___ ___

6. 90 80 ___ ___ ___

visit twinkl.com